Name:_____ Score: _____

Please count the objects in each box and write your answer on the line.

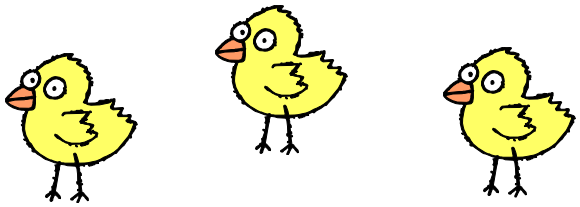

Total: _____

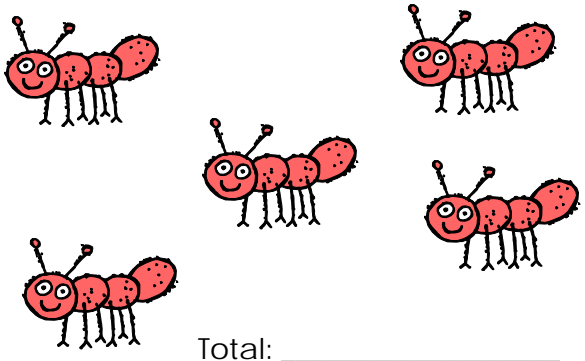

Total: _____

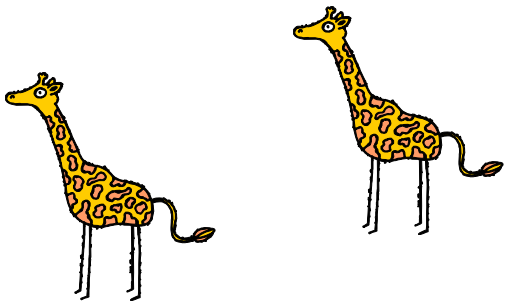

Total: _____

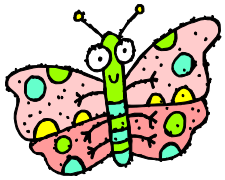

Total: _____

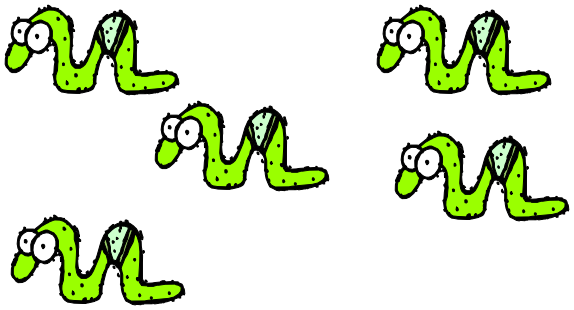

Total: _____

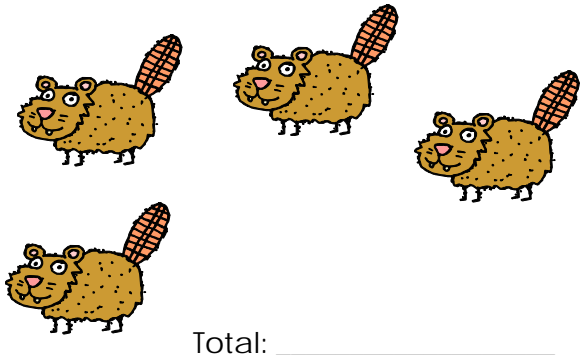

Total: _____

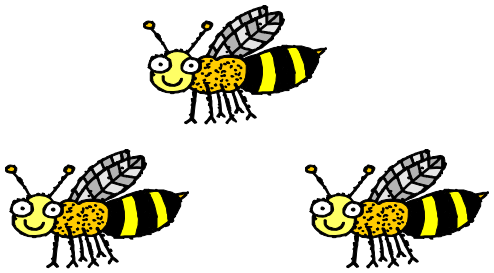

Total: _____

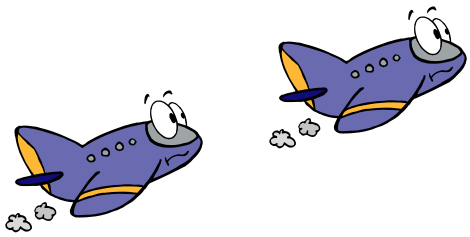

Total: _____

©2007EducationCreations