Name: _____ Score: _____

Morning Math

Today is: _____

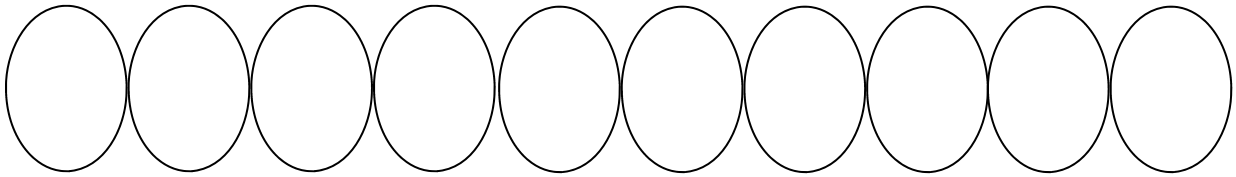

Write the numbers from 101 to 110. Color the number that is 2 more than 105 orange.

How many?

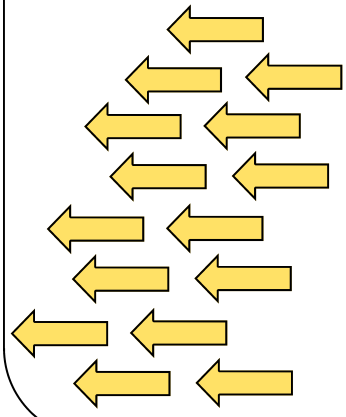

_____

The arrows point _____.

○ left

○ right

How many more to make ten?

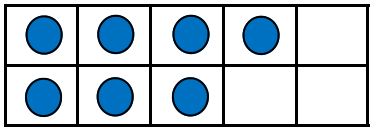

_____

Mark the correct answer.

$$\begin{array}{r} 7 \\ +\ 8 \\ \hline \end{array}$$

15 ○ 18 ○ 17 ○

Write the number that comes after.

68 , _____

Write the number that comes before.

_____ , 72

Mark the true statement.

○ 5 − 0 = 5

○ 6 − 3 = 9

○ 7 − 3 = 6

$$\begin{array}{r} 6 \\ +\ 6 \\ \hline \end{array} \qquad \begin{array}{r} 8 \\ +\ 5 \\ \hline \end{array} \qquad \begin{array}{r} 5 \\ +\ 4 \\ \hline \end{array}$$

$$\begin{array}{r} 12 \\ -\ 6 \\ \hline \end{array} \qquad \begin{array}{r} 11 \\ -\ 9 \\ \hline \end{array}$$

©2012EducationCreations

Name: _____ Score: _____

Math Homework

Today is: _____

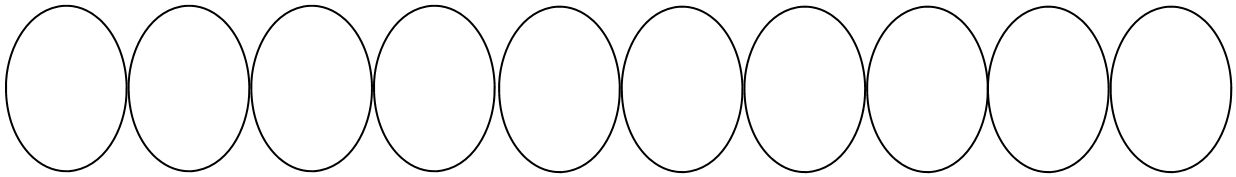

Write the numbers from 101 to 110. Color the number that is 2 less than 105 red.

How many?

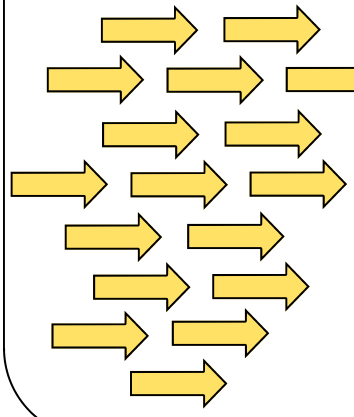

_____

The arrows point _____.

○ left

○ right

How many more to make ten?

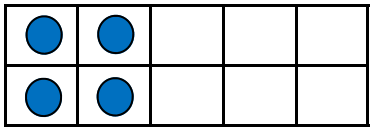

_____

Mark the correct answer.

$$\begin{array}{r} 9 \\ +\ 8 \\ \hline \end{array}$$

15 ○ 18 ○ 17 ○

Write the number that comes after.

77 , _____

Write the number that comes before.

_____ , 60

Mark the true statement.

○ 5 − 5 = 1

○ 8 − 2 = 10

○ 6 − 3 = 3

$$\begin{array}{r} 9 \\ +\ 3 \\ \hline \end{array} \qquad \begin{array}{r} 5 \\ +\ 6 \\ \hline \end{array} \qquad \begin{array}{r} 8 \\ +\ 6 \\ \hline \end{array}$$

$$\begin{array}{r} 12 \\ -\ 5 \\ \hline \end{array} \qquad \begin{array}{r} 11 \\ -\ 6 \\ \hline \end{array}$$

©2012EducationCreations

Name: _____ Score: _____

Morning Math

Today is: _____

Write the numbers from 101 to 110. Color the number that is 2 more than 103 blue.

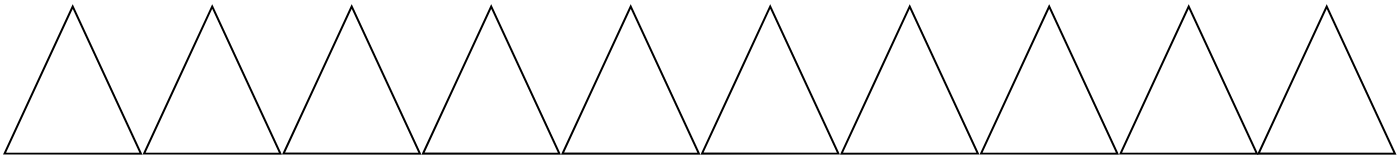

- Please label the rectangles in order of length from smallest to largest.

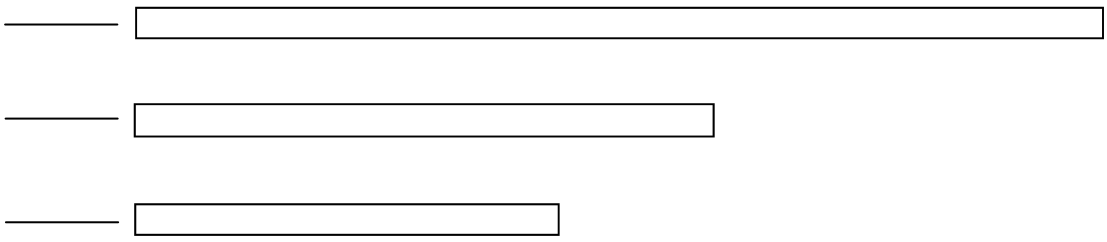

Draw the hands on the clock.

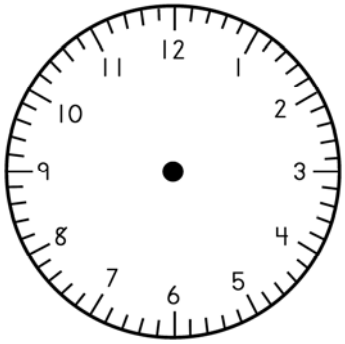

2 : 00

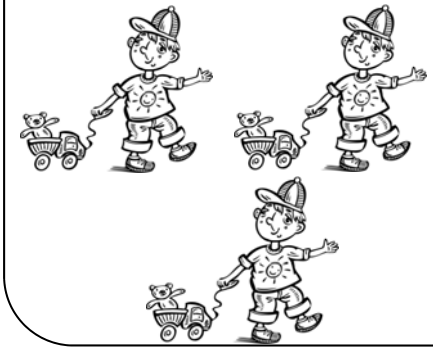

How many total legs on the boys?

○ 3

○ 6

○ 8

7	9	2
+ 7	+ 9	+ 2

8	12
− 3	− 7

©2012EducationCreations

Name: _____ Score: _____

Math Homework

Today is: _____

Write the numbers from 101 to 110. Color the number that is 2 less than 108 blue.

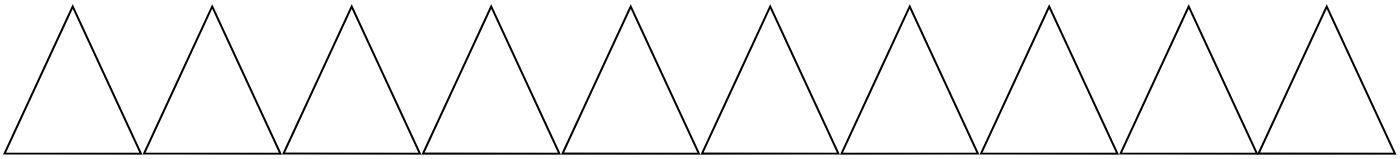

- Please label the rectangles in order of length from smallest to largest.

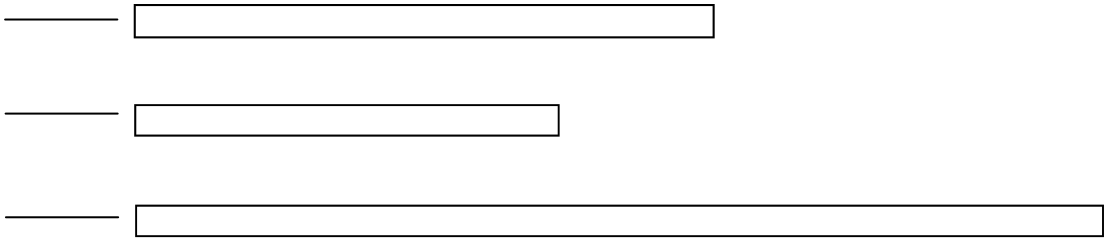

Draw the hands on the clock.

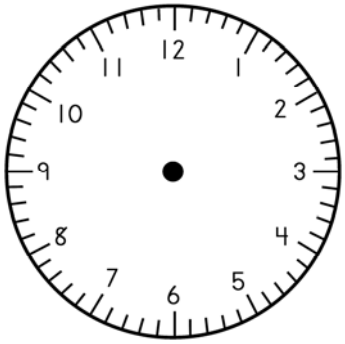

10 : 00

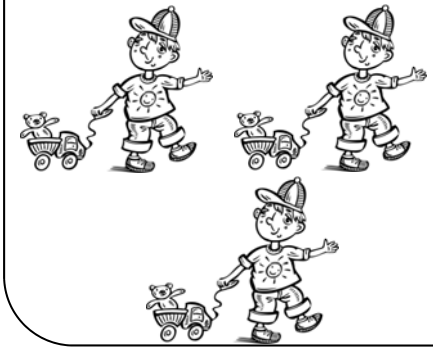

How many trucks?

○ 3

○ 6

○ 8

3	8	7
+ 6	+ 5	+ 2

9	12
− 8	− 9

©2012EducationCreations

Name: _____ Score: _____

Morning Math

Today is: _____

Continue counting. Color the number that is 2 more than 83 green.

79	80								

- Circle groups of ten. How many?
- How many ones?

x x x x x
x x x x x

x x x x x
x x x x x

x x x x x
x x x x x

x x x x x
x x x x x

x x x x x
x x x x x

x x x x x
x x x x x

x

x

x x

Tens: _____ Ones: _____

Find the missing number.

8 − ☐ = 3

Find the missing number.

6 + ☐ = 13

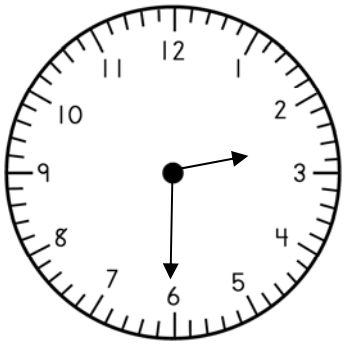

What is the time?

☐ :

5	3	9
+ 6	+ 3	+ 6
_____	_____	_____

13	7	8
− 7	− 7	− 4
_____	_____	_____

©2012EducationCreations

Name: _____ Score: _____

Math Homework

Today is: _____

Continue counting. Color the number that is 2 less than 80 green.

76	77								

- Circle groups of ten. How many?
- How many ones?

x x x x x
x x x x x

x x x x x
x x x x x

x x x x x
x x x x x

x x x x x
x x x x x

x x x x x
x x x x x

x x x x x
x x x x x

x x x x x
x x x x x

x x x x x
x x x x x

x x x x x
x x x x x

x

x

Tens: _____ Ones: _____

Find the missing number.

9 − ☐ = 5

Find the missing number.

8 + ☐ = 13

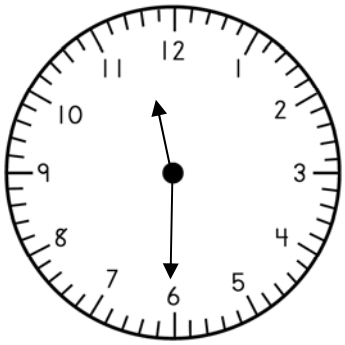

What is the time?

☐ : ☐

9	7	4
+ 7	+ 5	+ 3
_____	_____	_____

13	9	6
− 8	− 6	− 0
_____	_____	_____

©2012EducationCreations

Name: _____ Score: _____

Morning Math

Today is: _____

Write the numbers from 101 to 110. Color the number that is 2 more than 103 yellow.

- What is the **sum** of 20 plus 10 more?

$$\begin{array}{r} 20 \\ +\ 10 \\ \hline \end{array}$$

- What is the **sum** of 28 plus 10 more?

$$\begin{array}{r} 28 \\ +\ 10 \\ \hline \end{array}$$

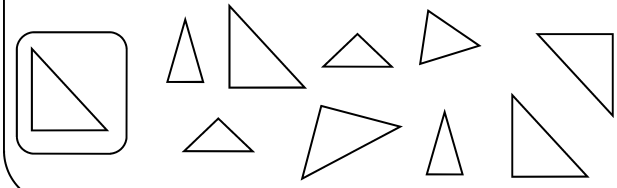

Color the shapes that are **congruent** to the shape in the box blue.

- Write the number represented by the tally marks.

~~||||~~ ~~||||~~ |||| _____

carrots						
corn						
peas						

- More kids like _____.

○ carrots ○ corn ○ peas

- How many kids like peas?

○ 6 ○ 3 ○ 5

$$\begin{array}{r} 10 \\ +\ 10 \\ \hline \end{array} \qquad 7 + 5 = \_\_\_\_$$

$$\begin{array}{r} 8 \\ -\ 6 \\ \hline \end{array} \qquad 13 - 6 = \_\_\_\_$$

©2012EducationCreations

Name: _____ Score: _____

Math Homework

Today is: _____

Write the numbers from 101 to 110. Color the number that is 2 less than 108 orange.

- What is the **sum** of 17 plus 10 more?

$$\begin{array}{r} 17 \\ +\ 10 \\ \hline \end{array}$$

- What is the **sum** of 25 plus 10 more?

$$\begin{array}{r} 25 \\ +\ 10 \\ \hline \end{array}$$

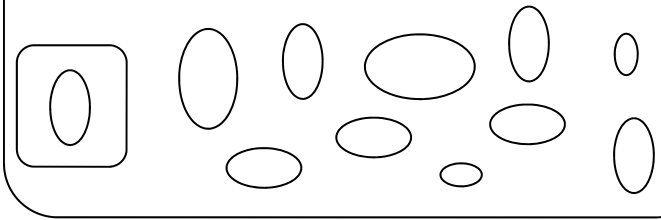

Color the shapes that are **congruent** to the shape in the box blue.

- Write the number represented by the tally marks.

~~||||~~ ~~||||~~ ||| _____

carrots						
corn						
peas						

- More kids like _____.

○ carrots ○ corn ○ peas

- How many kids like carrots?

○ 4 ○ 6 ○ 2

$$\begin{array}{r} 4 \\ +\ 9 \\ \hline \end{array} \qquad 7 + 7 = \_\_\_\_$$

$$\begin{array}{r} 6 \\ -\ 2 \\ \hline \end{array} \qquad 13 - 8 = \_\_\_\_$$

©2012EducationCreations

Name: _____ Score: _____

Morning Math Test

Color the even numbers orange. The even numbers are 2, 4, 6, 8, and 10.

1 2 3 4 5 6 7 8 9 10

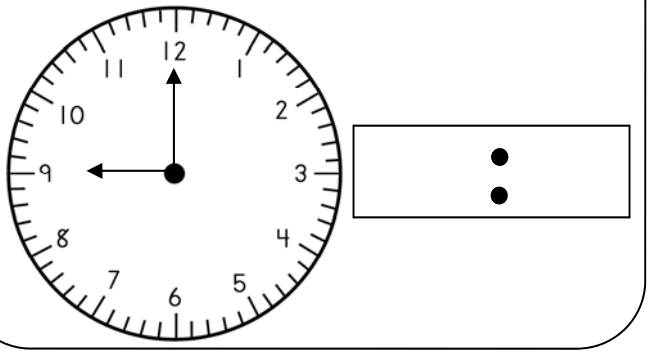

What is the time?

Write the number your teacher reads to you.

_____

Use > or <

26 ◯ 33 35 ◯ 31

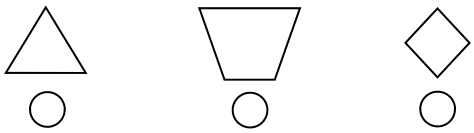

Mark the trapezoid.

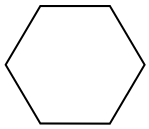

How many angles?

_____

Mark the true statement.

◯ 5 + 6 = 4 + 8

◯ 7 + 2 = 2 + 7

◯ 3 + 5 = 5 + 4

6	9	3	7	12
+ 5	+ 7	+ 3	− 4	− 4
_____	_____	_____	_____	_____

©2012EducationCreations

Name: _____ Score: _____

Math Homework

Color the odd numbers blue. The odd numbers are 1, 3, 5, 7, and 9.

1 2 3 4 5 6 7 8 9 10

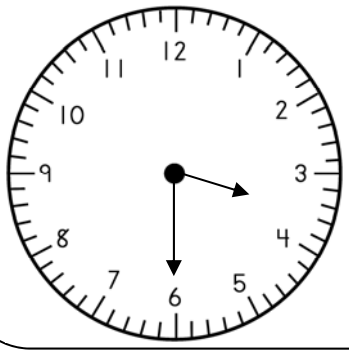

What is the time?

:

Write the number that is 2 more than 15.

_____

Use > or <

32 ◯ 30 37 ◯ 39

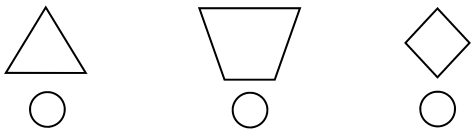

Mark the triangle.

○ ○ ○

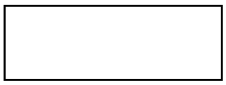

How many angles?

_____

Mark the true statement.

○ 6 + 6 = 8 + 5

○ 9 + 2 = 2 + 8

○ 3 + 7 = 7 + 3

5	7	8	8	12
+ 5	+ 7	+ 4	− 7	− 9
_____	_____	_____	_____	_____

©2012EducationCreations